Numele _____ Data_____

Adunarea și scăderea in concentrul 0-10

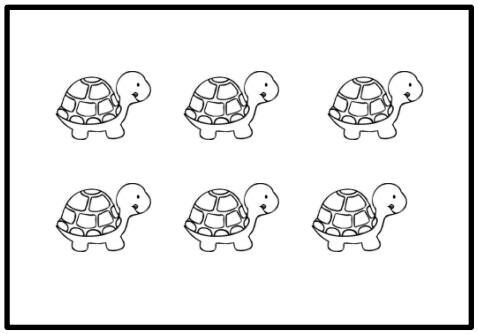

+

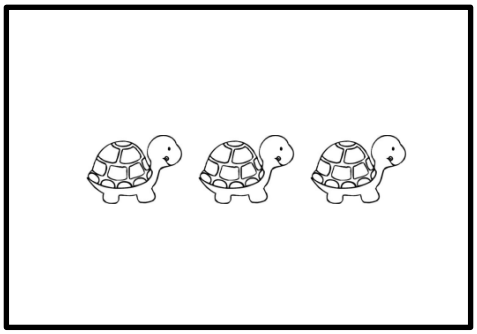

= ☐

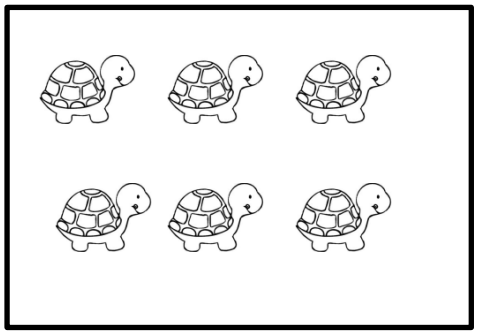

+

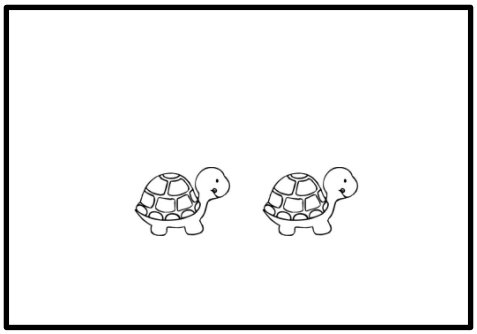

= ☐

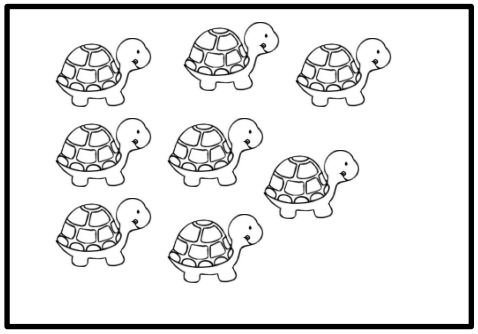

-

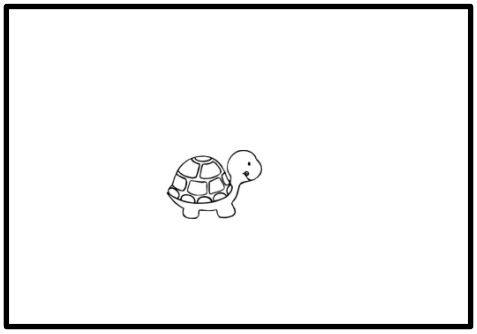

= ☐

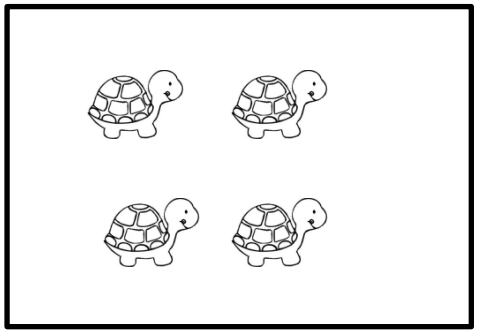

-

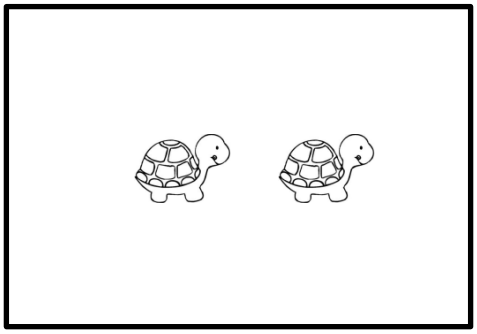

= ☐

http://clasazero.blogspot.ro/